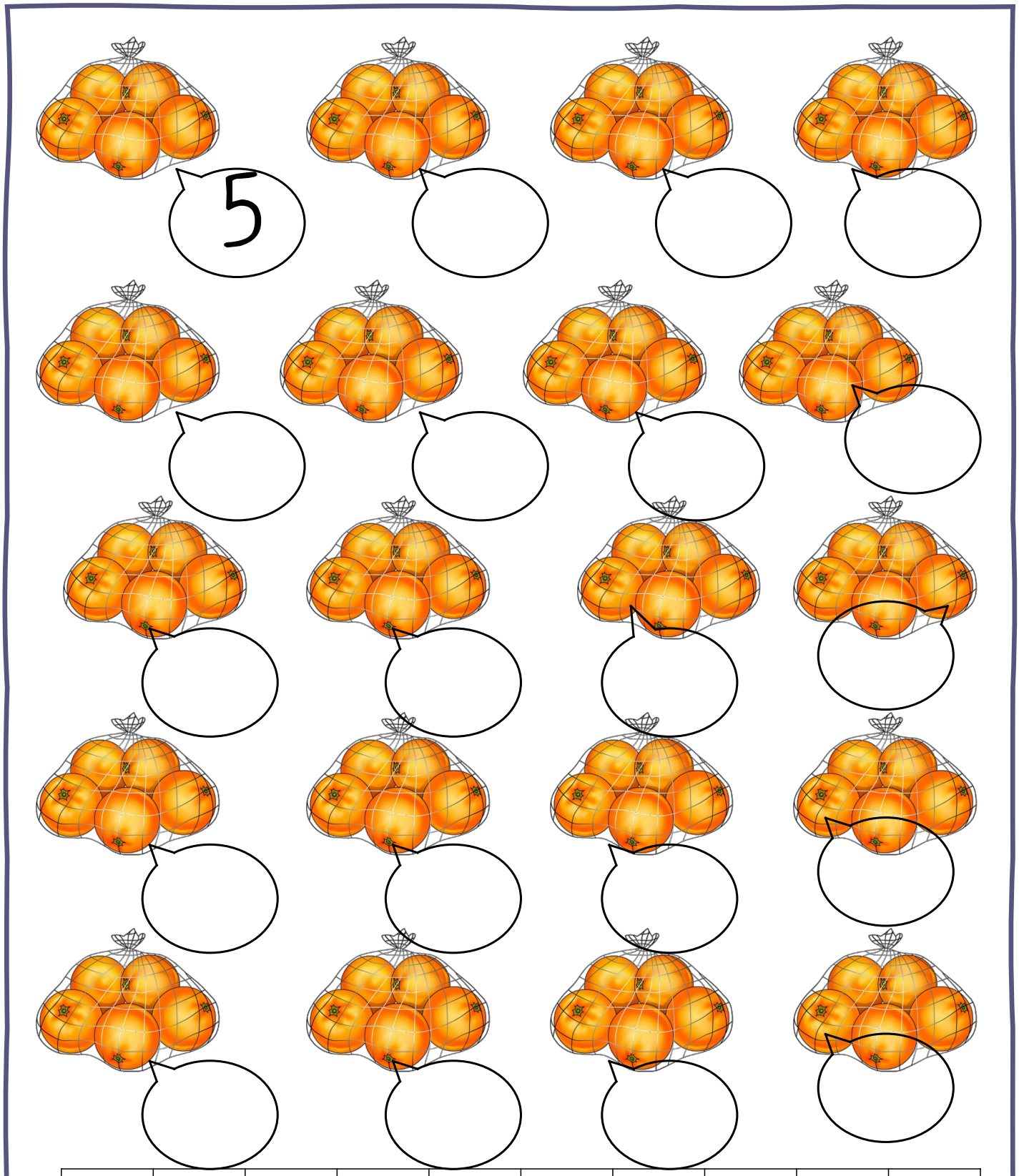

Conpleta la serie de 5 en 5. Escribe después en los cuadros la serie que has creado.

Contamos de 5 en 5

5									

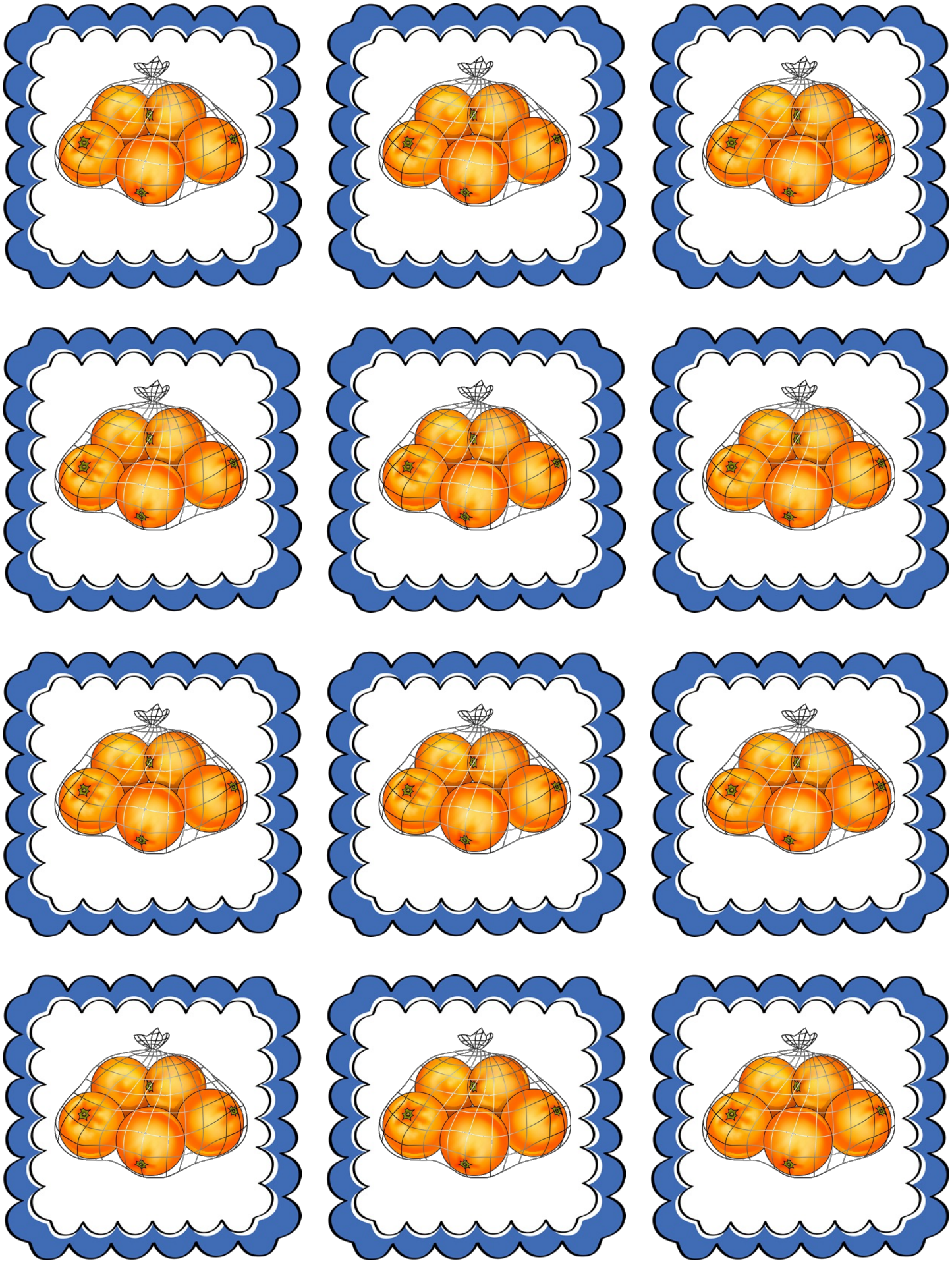

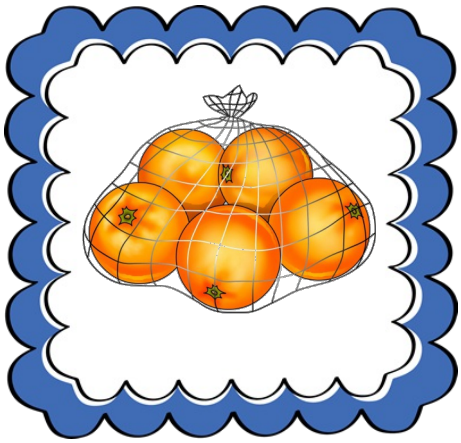
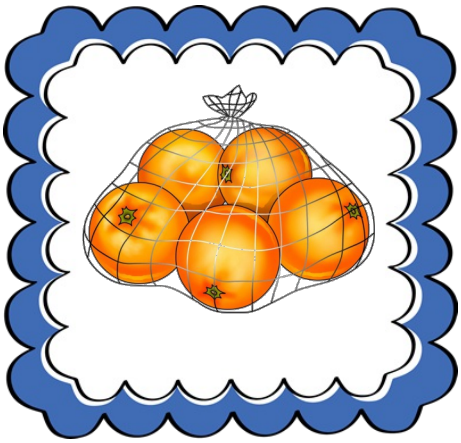
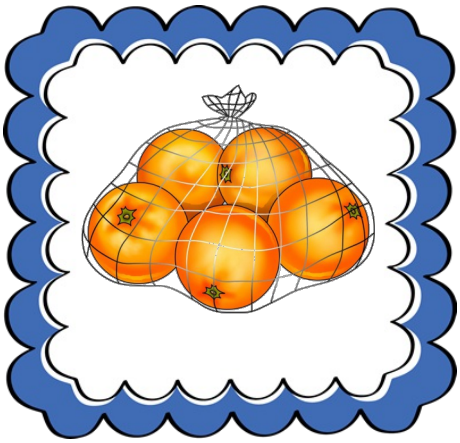
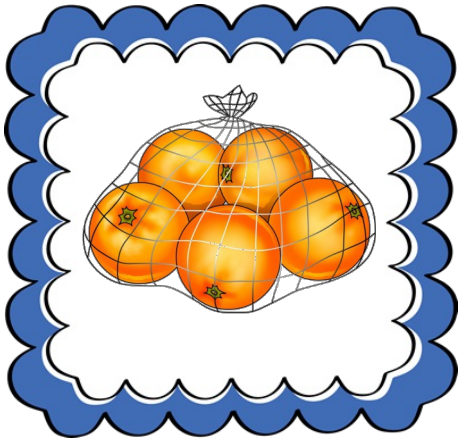
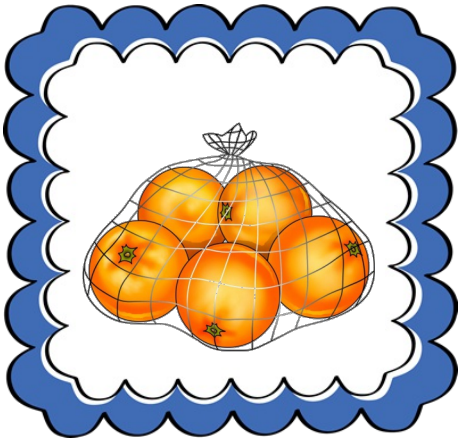
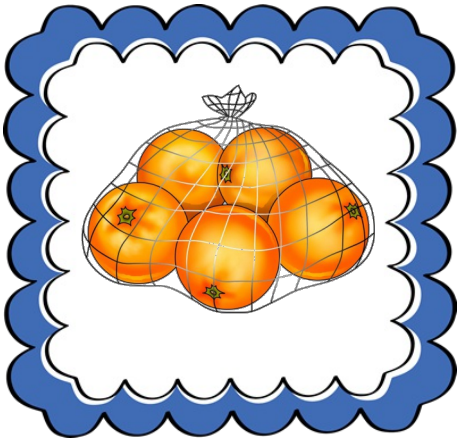
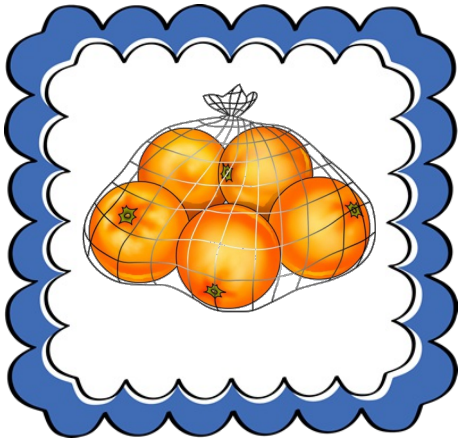
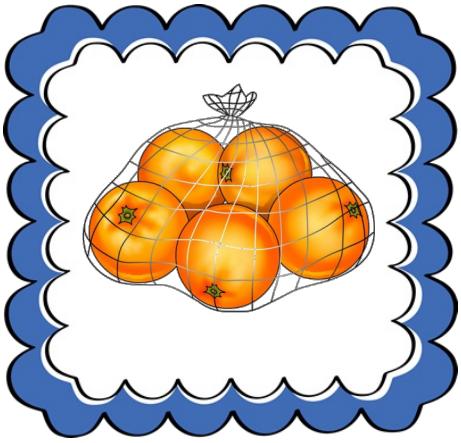

5

10

15

20

aulapt.org

Blog de recursos para la elaboración de A.C.I.S.

25 30 35

40 45 50

55 60 65

70 75 80

aulapt.org
Blog de recursos para la elaboración de A.C.I.S.

85

90

95

100

aulapt.org
Blog de recursos para la elaboración de A.C.I.S.