Quiz de Fracciones

aulapt.org

Blog de recursos para la elaboración de A.C.I.S.

¿Qué fracción de los círculos es rojo?

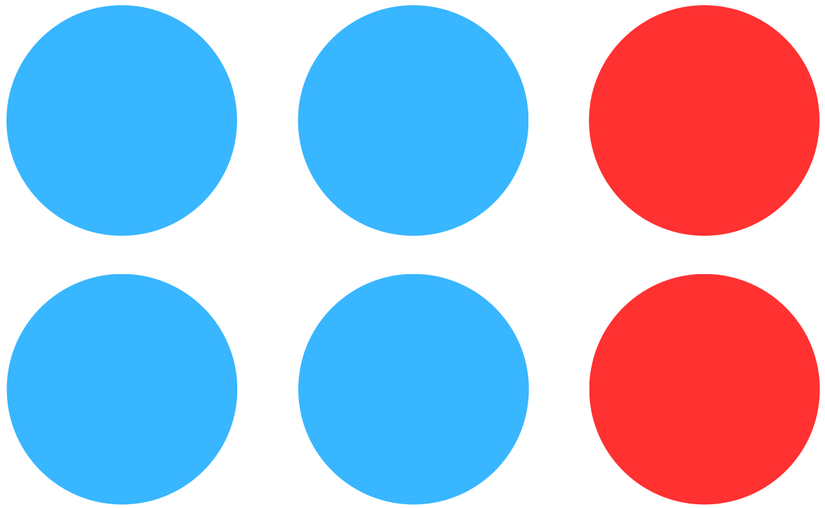

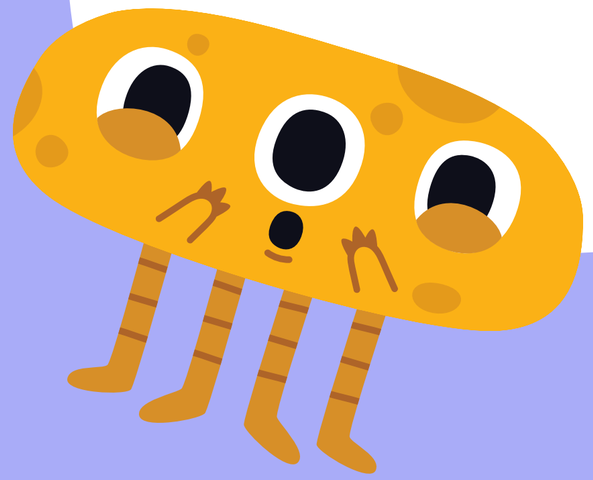

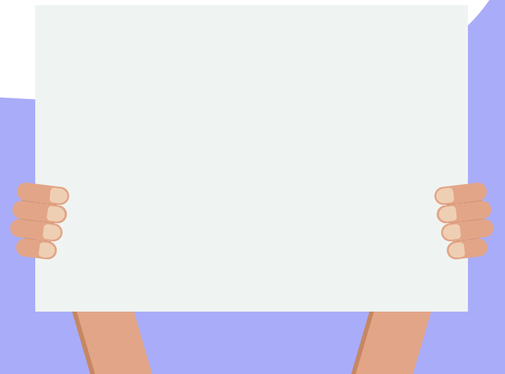

¿Qué fracción de los círculos es rojo?

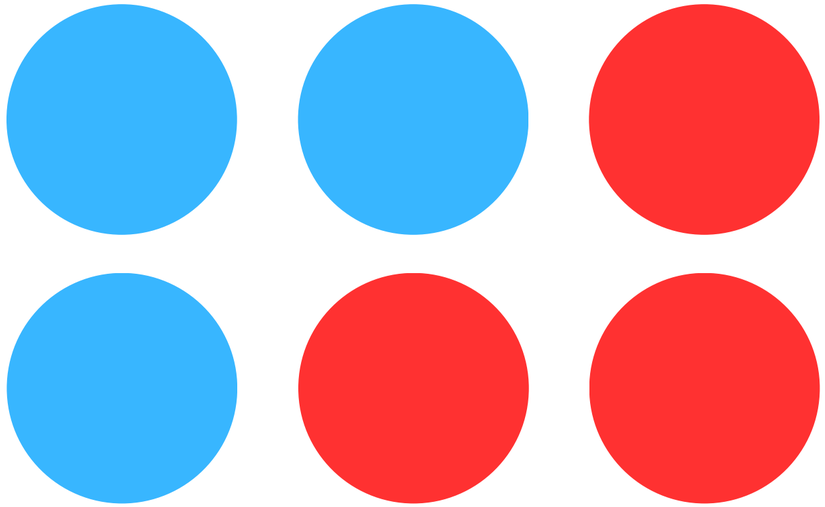

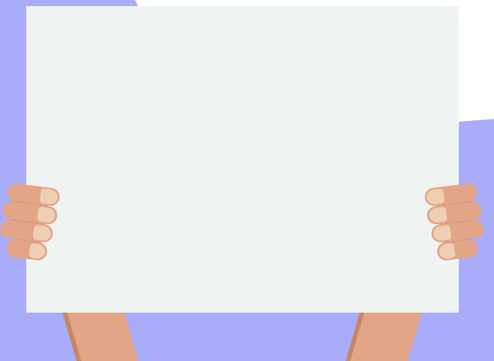

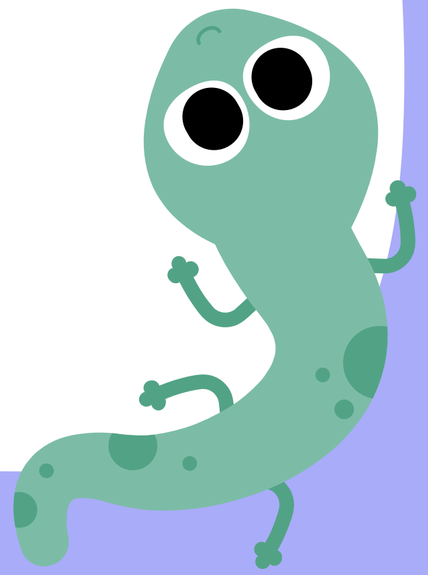

¿Qué fracción de los círculos es rojo?

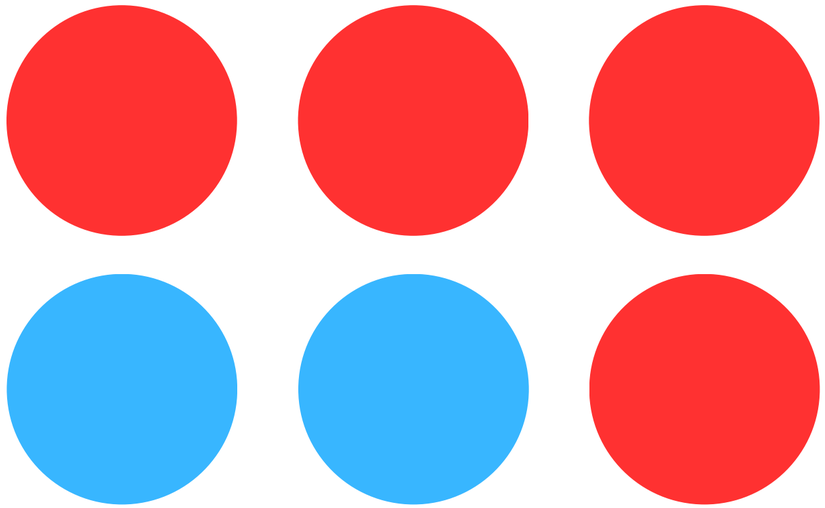

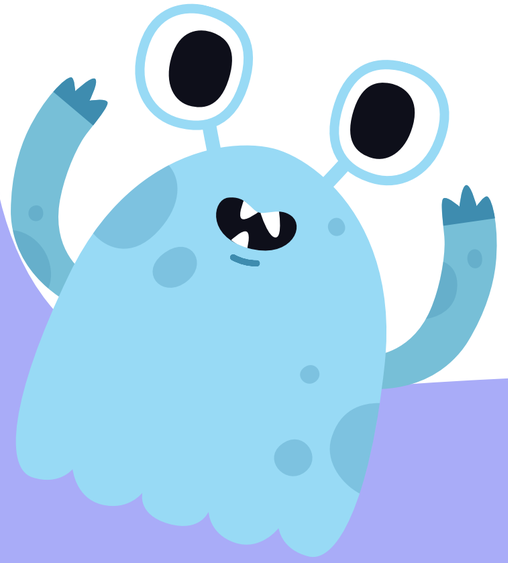

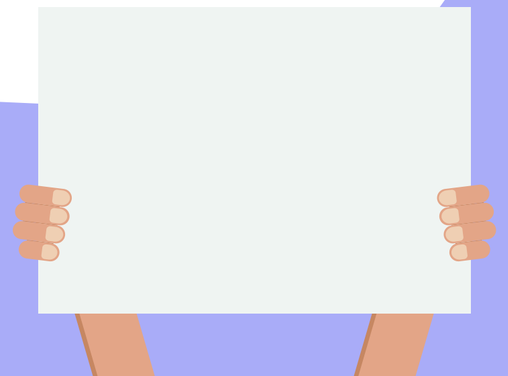

¿Qué fracción de los círculos es rojo?

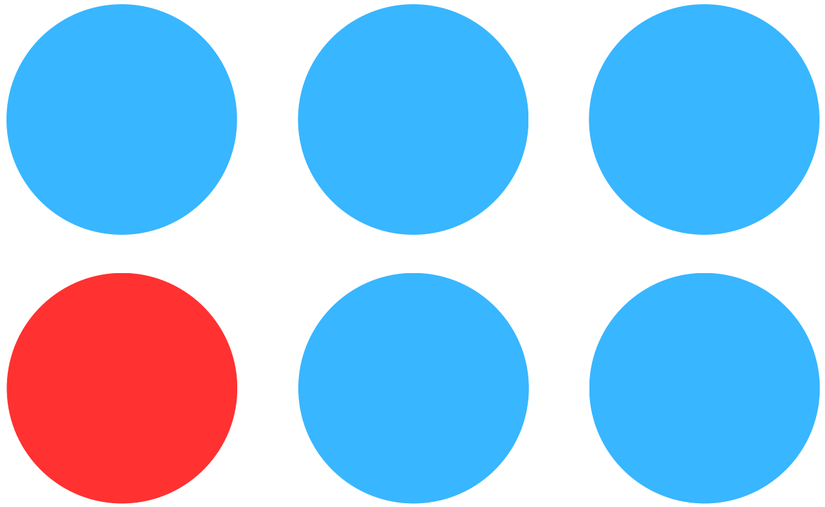

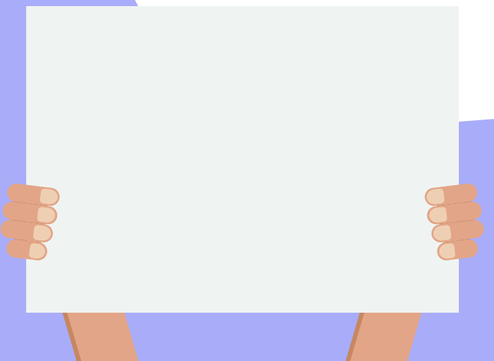

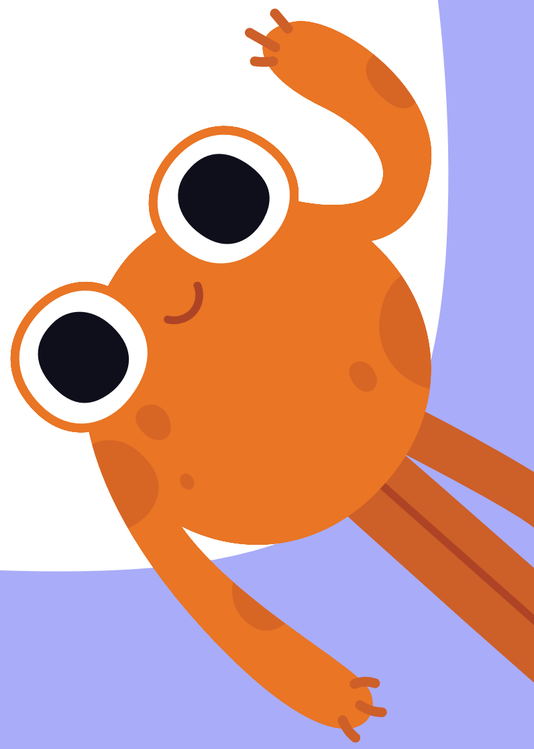

¿Qué fracción de las formas son cuadrados?

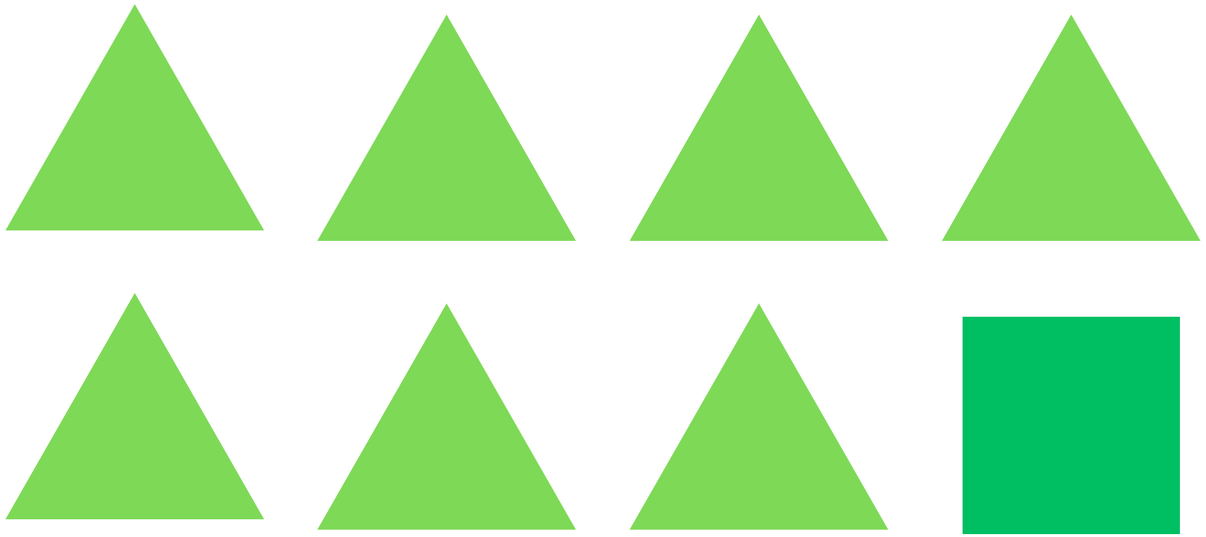

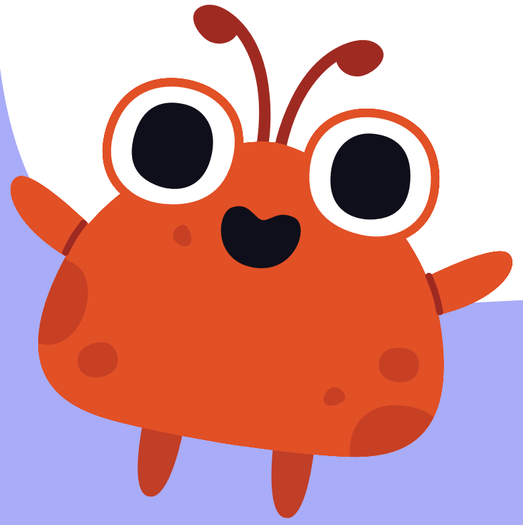

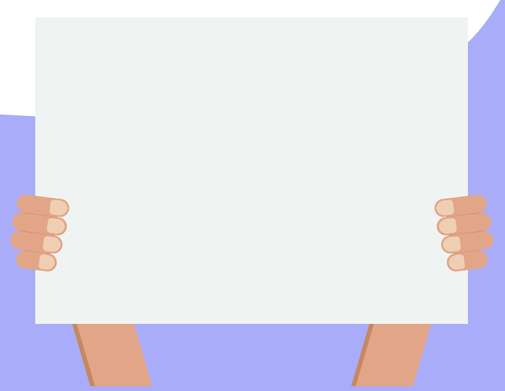

¿Qué fracción de las formas son cuadrados?

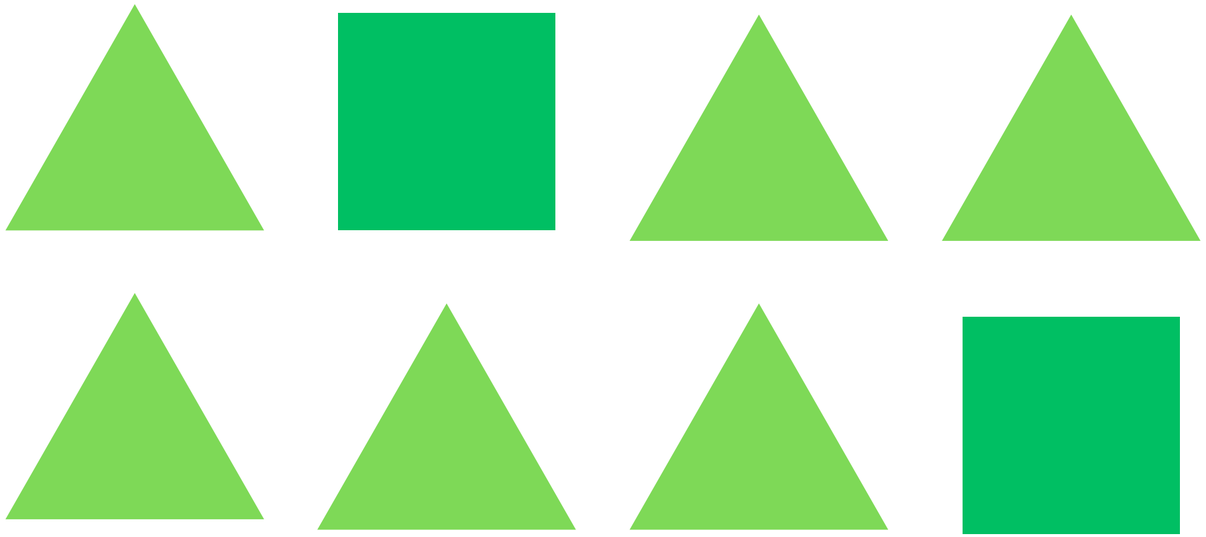

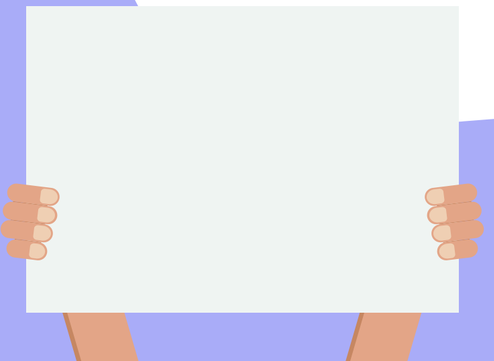

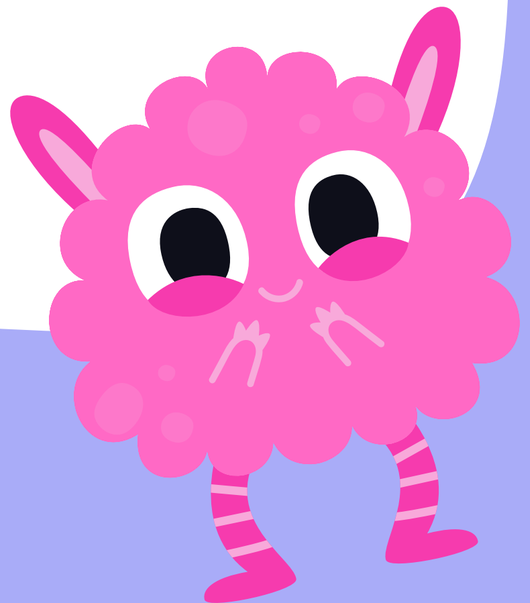

¿Qué fracción de las formas son cuadrados?

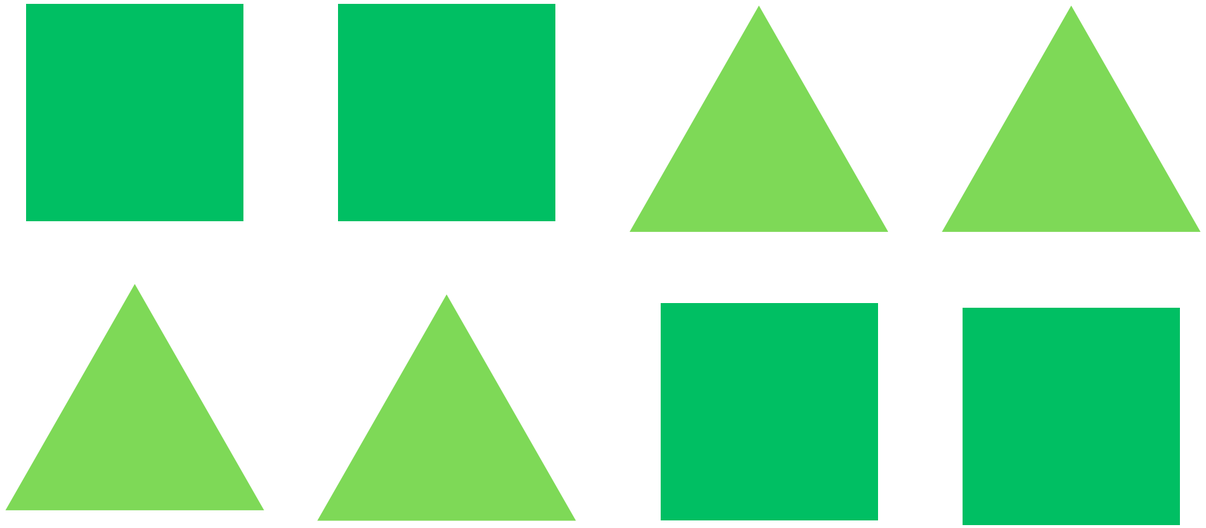

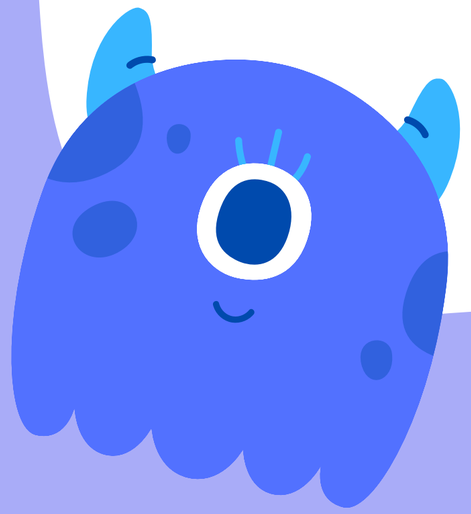

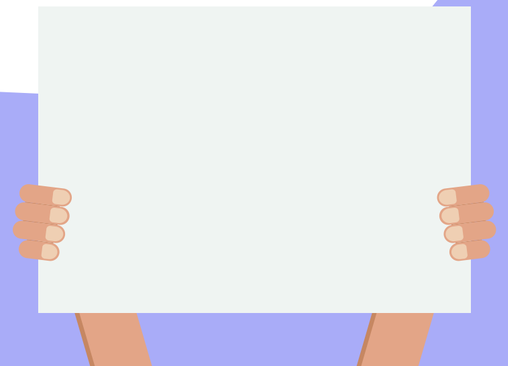

¿Qué fracción de las formas son amarillas?

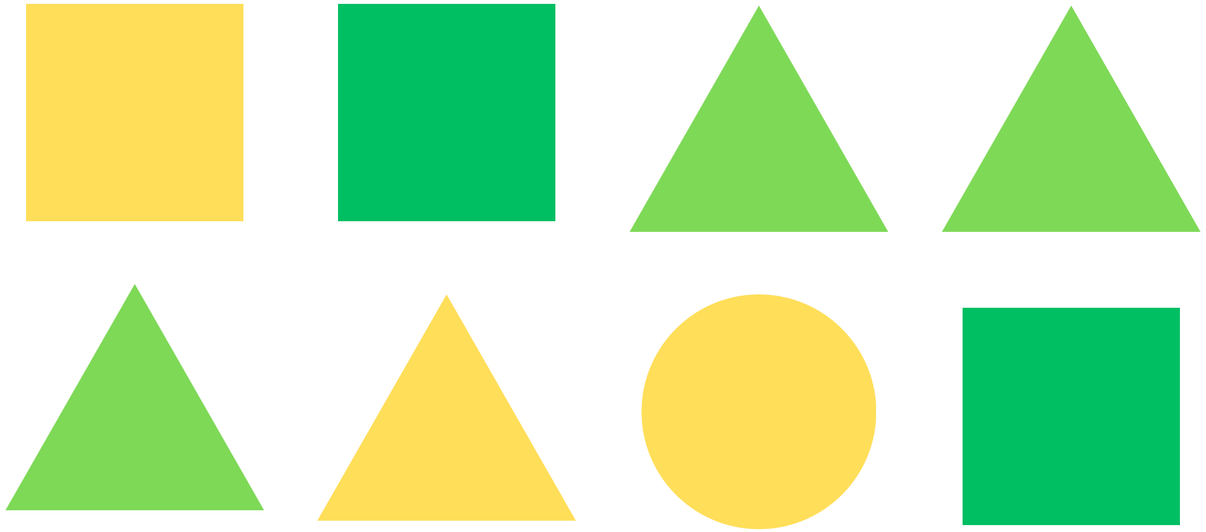

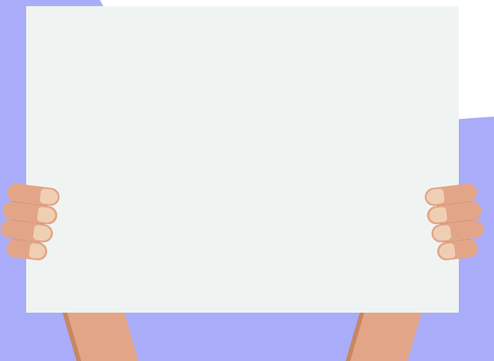

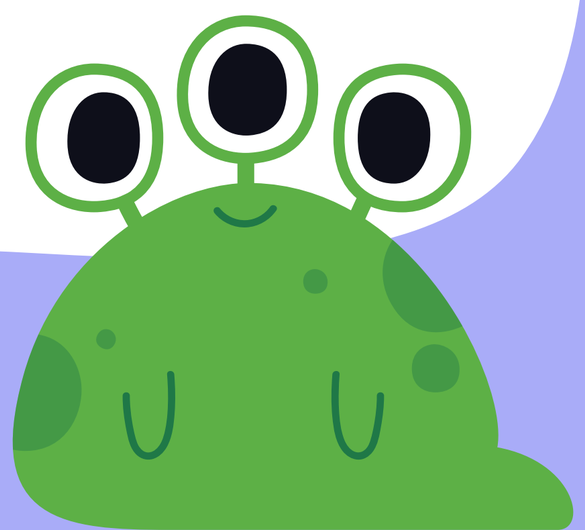

¿Qué fracción de las formas son verdes?

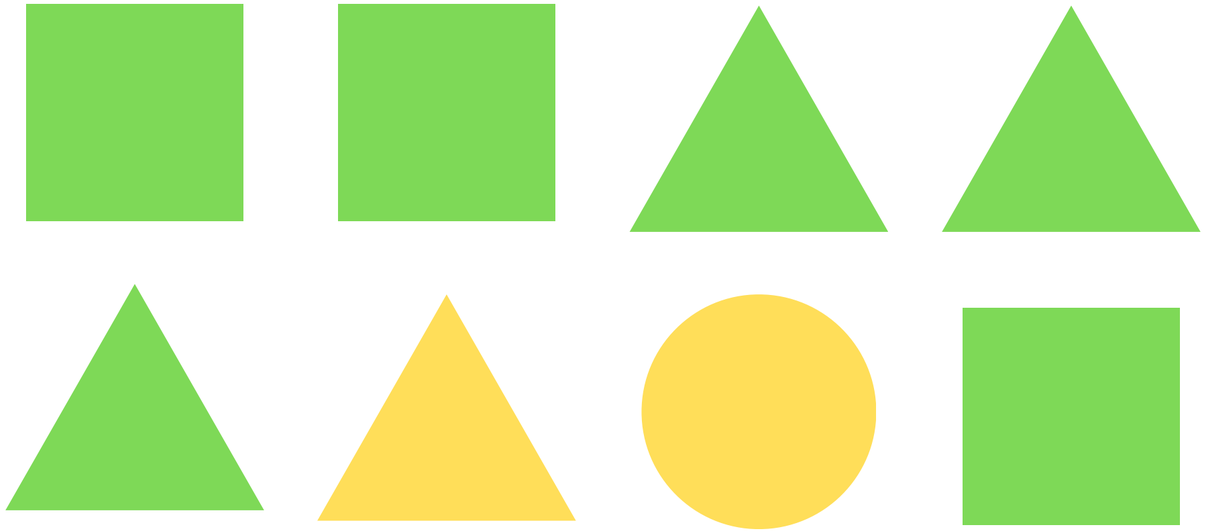

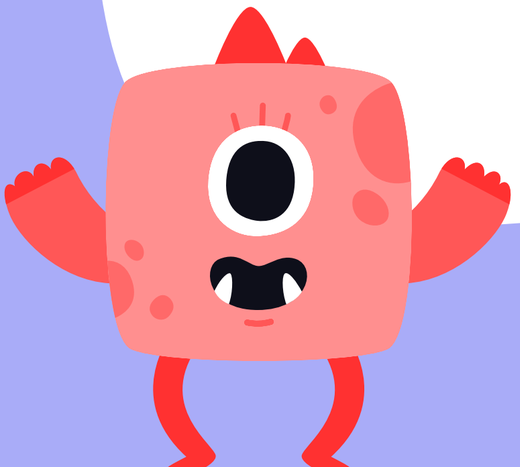

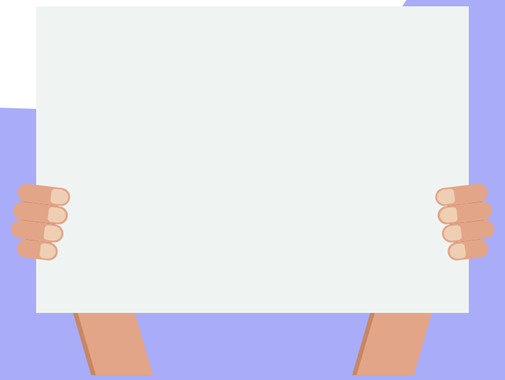

¿Qué fracción de las formas son círculos?

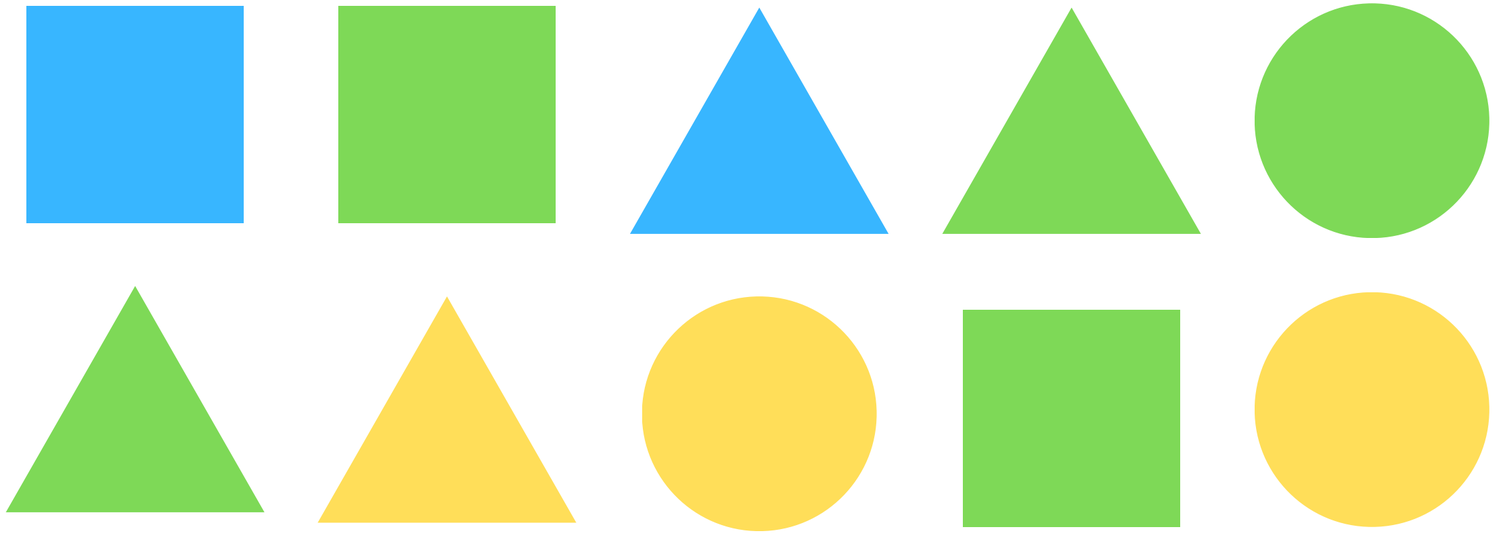

¿Qué fracción de las formas son triángulos?

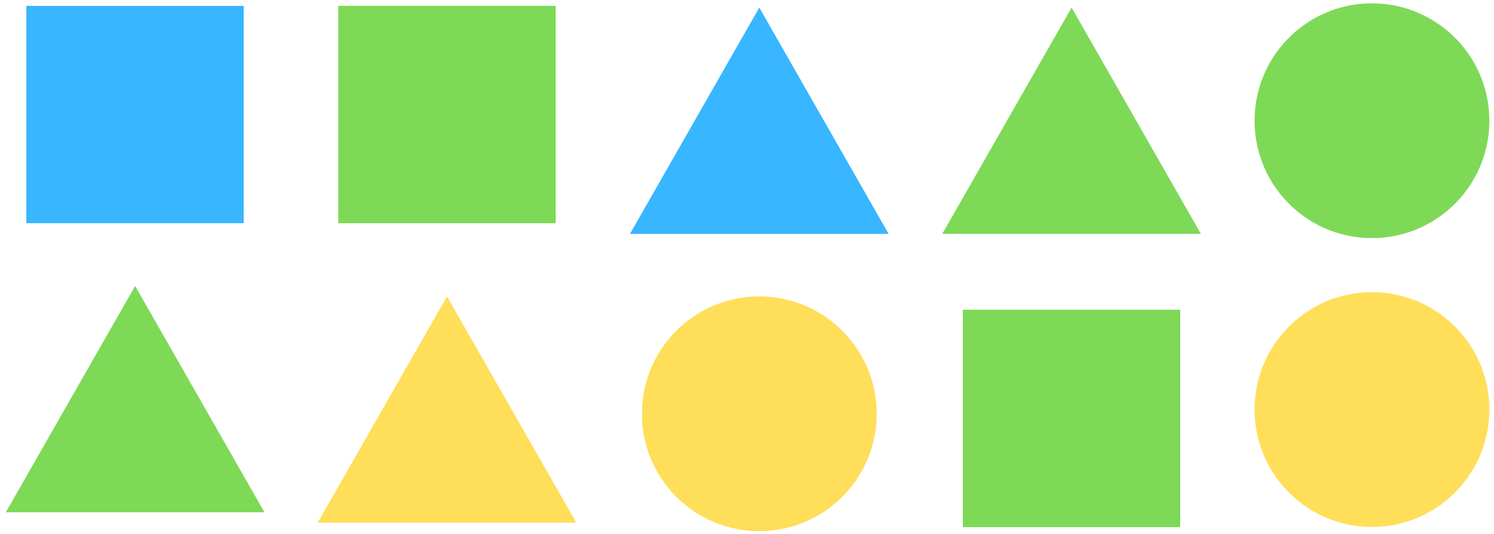

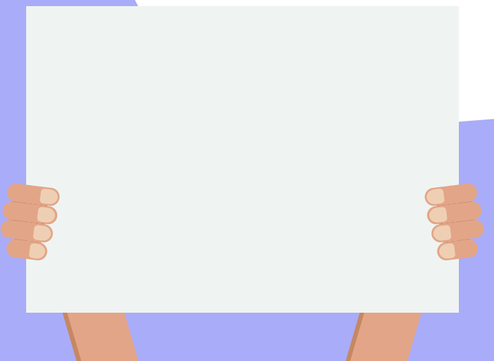

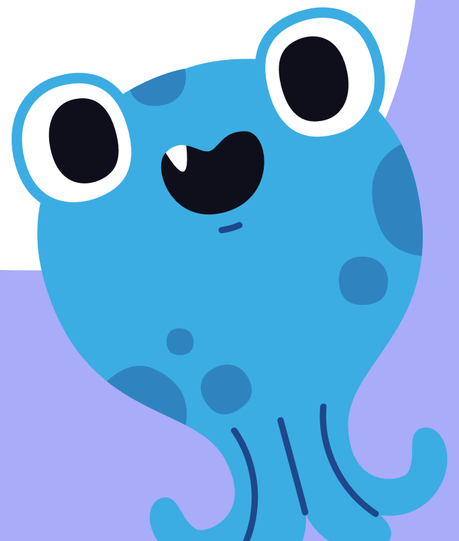