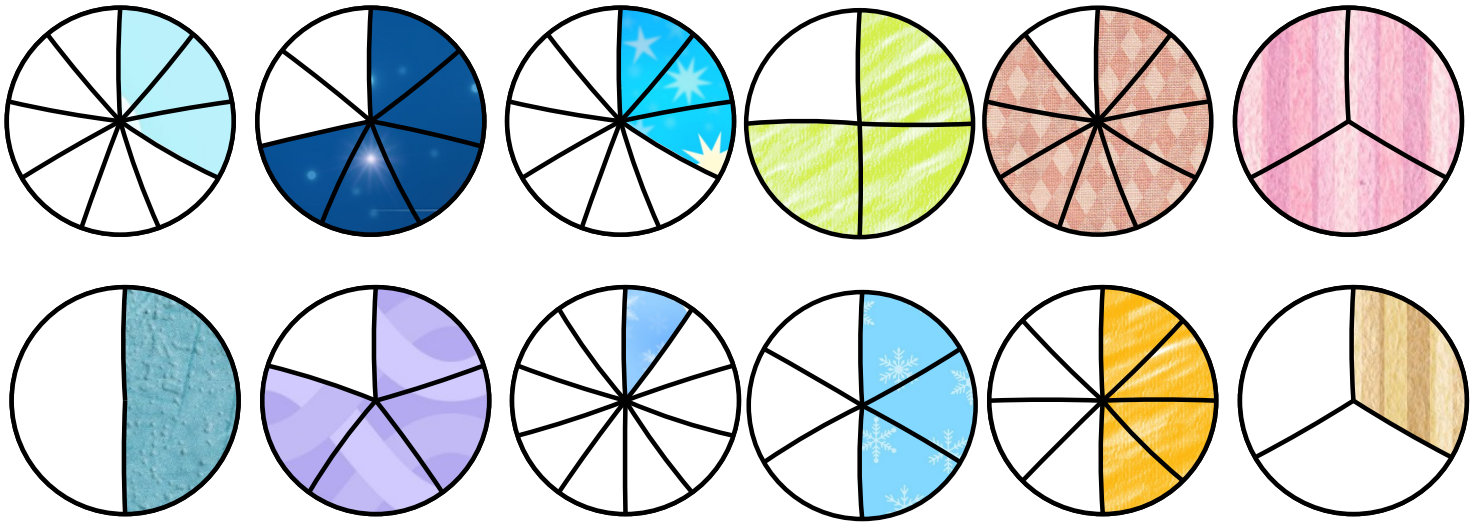

Recorta y pega en los cuadros la fracción indicada.

aulapt.org
Blog de recursos para la elaboración de A.C.I.S.

$\frac{3}{9}$	$\frac{3}{6}$	$\frac{8}{9}$
$\frac{4}{5}$	$\frac{3}{4}$	$\frac{1}{10}$
$\frac{1}{3}$	$\frac{4}{8}$	$\frac{5}{7}$
$\frac{3}{9}$	$\frac{3}{3}$	$\frac{1}{2}$