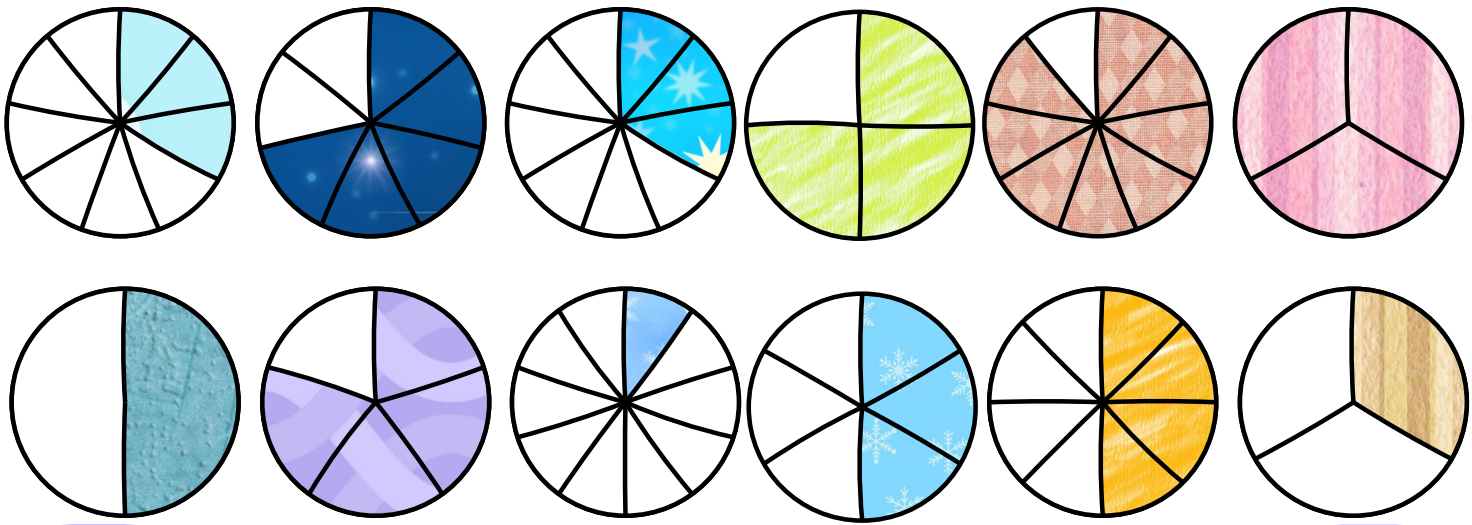

Recorta y pega en los cuadros la fracción indicada.
Escribe cómo se leen en la línea de abajo.

aulapt.org
Blog de recursos para la elaboración de A.C.I.S.

$\frac{3}{9}$ $\frac{3}{6}$ $\frac{8}{9}$

$\frac{4}{5}$ $\frac{3}{4}$ $\frac{1}{10}$

$\frac{1}{3}$ $\frac{4}{8}$ $\frac{5}{7}$

$\frac{3}{9}$ $\frac{3}{3}$ $\frac{1}{2}$