# NÚMEROS ENTEROS

Observa los termómetros y escribe la temperatura que marcan.

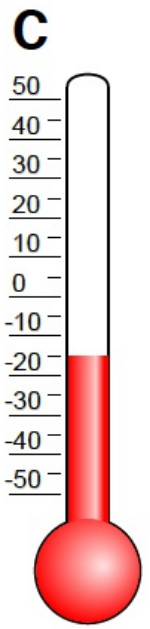


(1)_____

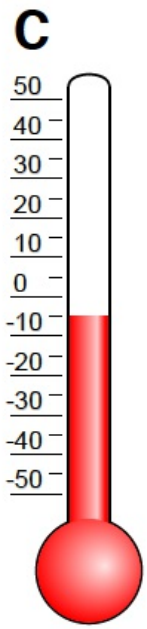


(2)_____

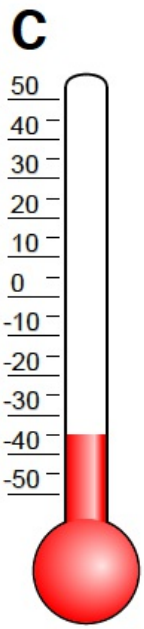


(3)_____

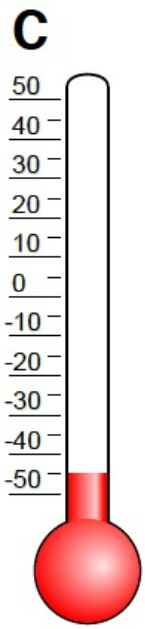


(4)_____

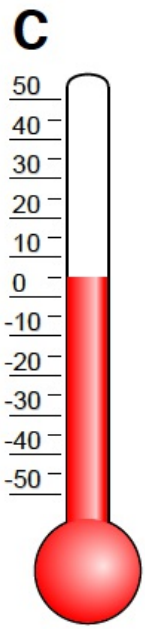


(5)_____

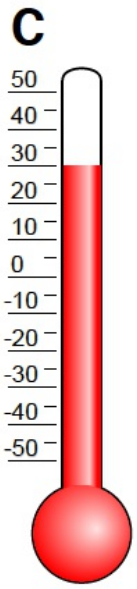


(6)_____

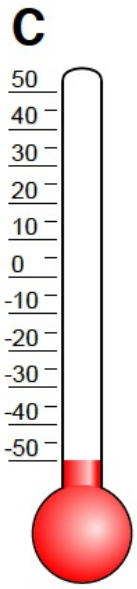


(7)_____

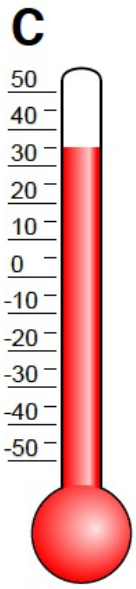


(8)_____

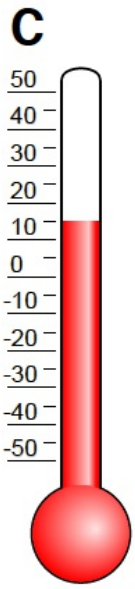


(9)_____

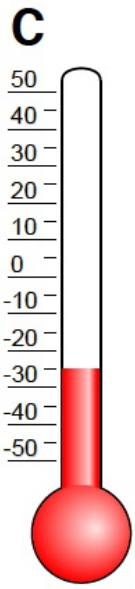


(10)_____